Telling Time Worksheet #5-3

Solutions

1) 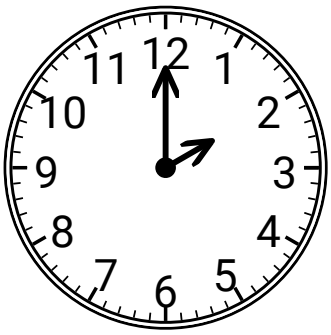

2 : 00

2) 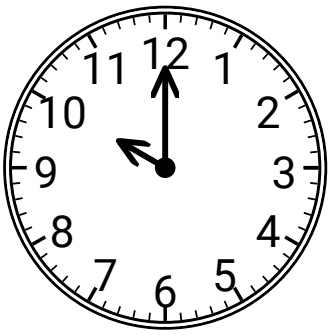

10 : 00

3) 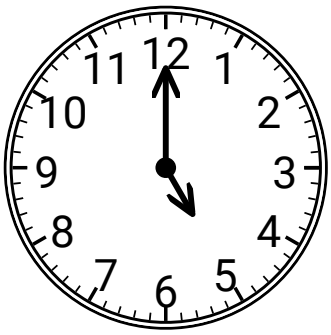

5 : 00

4) 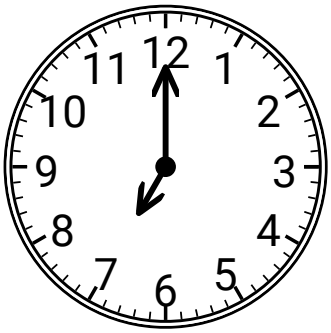

7 : 00

5) 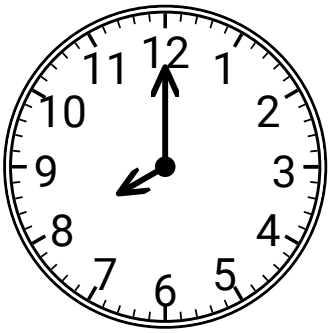

8 : 00

6) 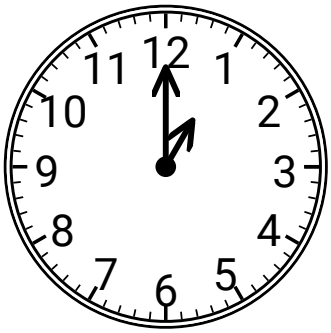

1 : 00

7) 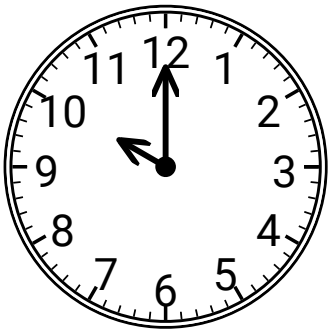

10 : 00

8) 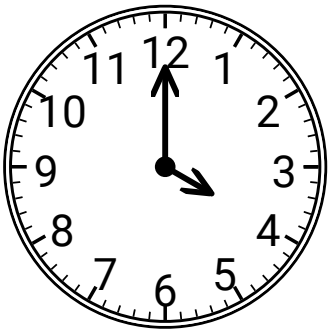

4 : 00

9) 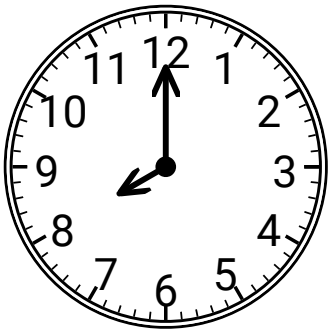

8 : 00

TEMPLATETROVE.COM