Telling Time Worksheet #4

Write the time shown below each clock.

1)

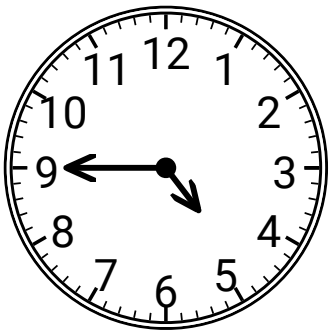

Quarter to ____

2)

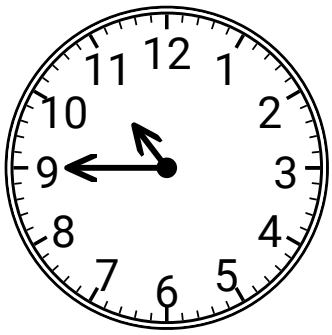

Quarter to ____

3)

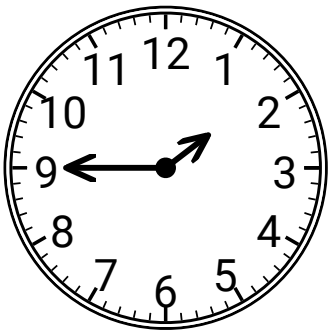

Quarter to ____

4)

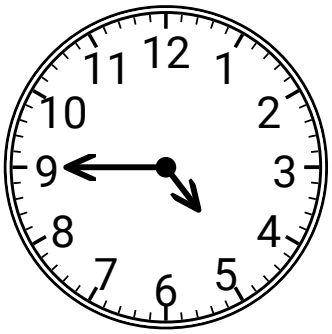

Quarter to ____

5)

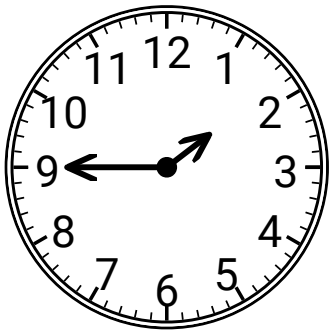

Quarter to ____

6)

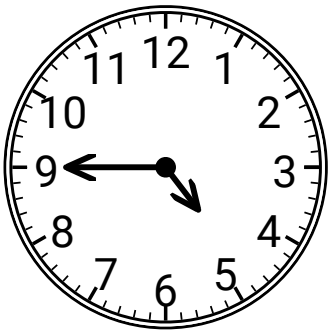

Quarter to ____

7)

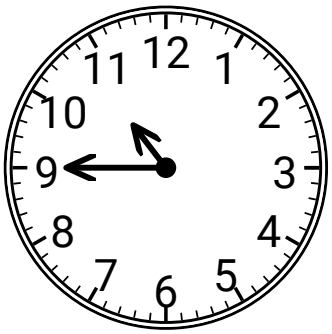

Quarter to ____

8)

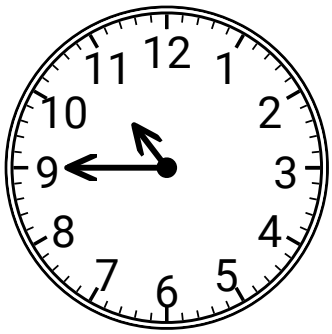

Quarter to ____

9)

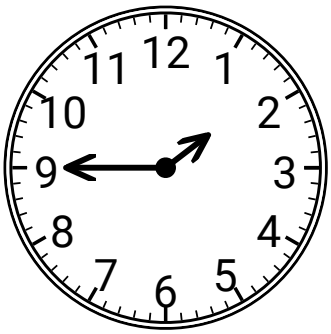

Quarter to ____

TEMPLATETROVE.COM