Telling Time Worksheet #4

Solutions

1)

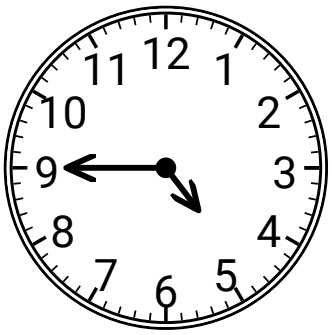

Quarter to 5:00

2)

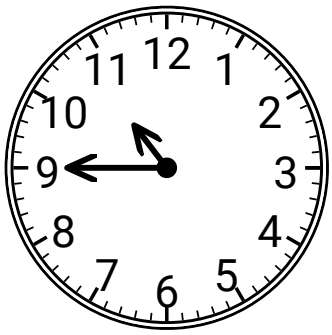

Quarter to 11:00

3)

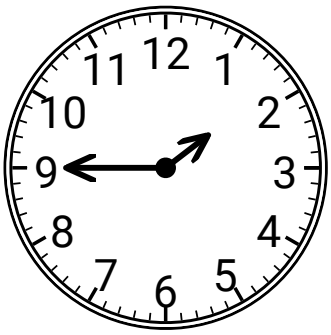

Quarter to 2:00

4)

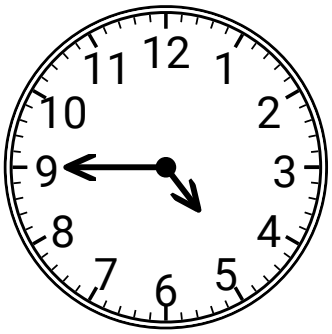

Quarter to 5:00

5)

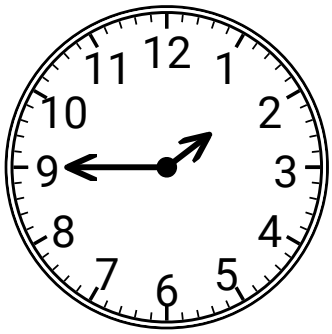

Quarter to 2:00

6)

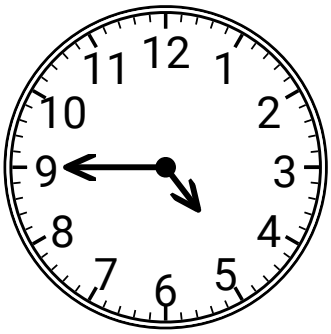

Quarter to 5:00

7)

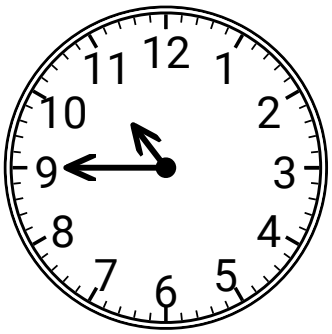

Quarter to 11:00

8)

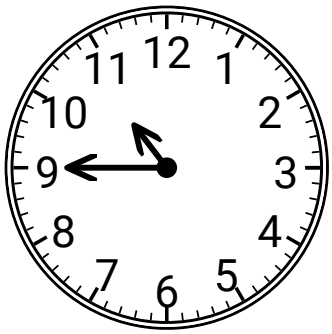

Quarter to 11:00

9)

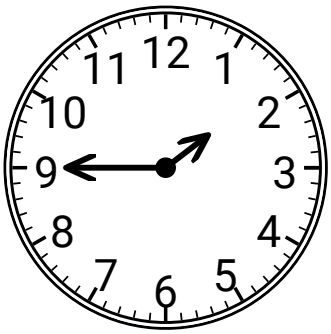

Quarter to 2:00

TEMPLATETROVE.COM