Telling Time Worksheet #4-5

Write the time shown below each clock.

1)

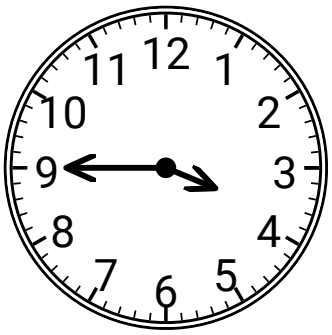

Quarter to _____

2)

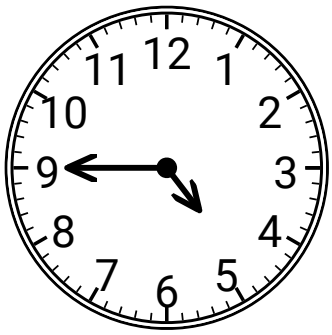

Quarter to _____

3)

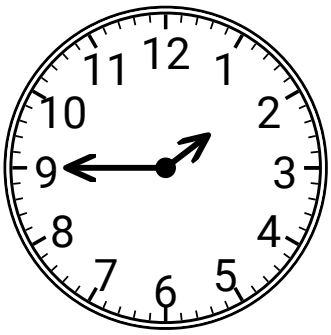

Quarter to _____

4)

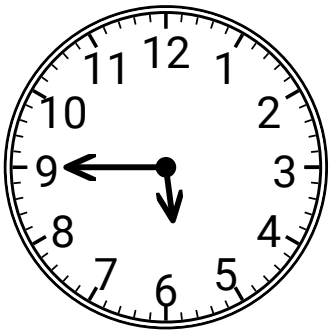

Quarter to _____

5)

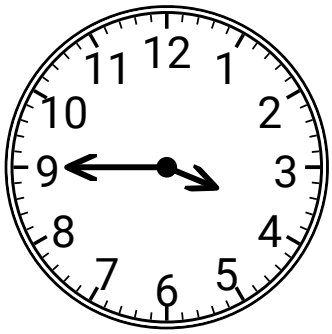

Quarter to _____

6)

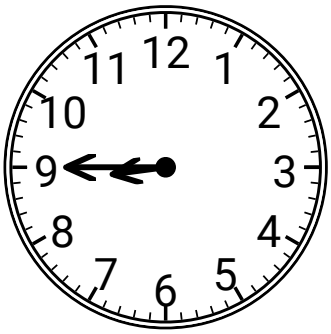

Quarter to _____

7)

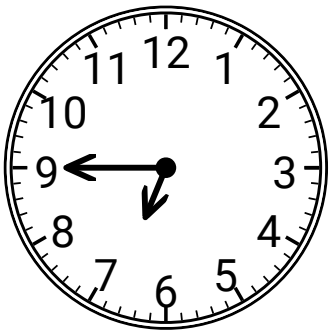

Quarter to _____

8)

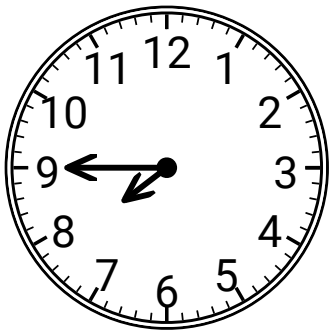

Quarter to _____

9)

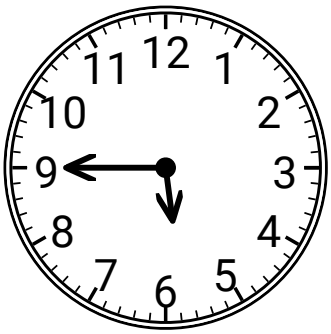

Quarter to _____

TEMPLATETROVE.COM