Telling Time Worksheet #4-5

Solutions

1)

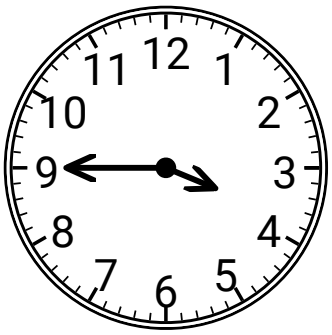

Quarter to 4:00

2)

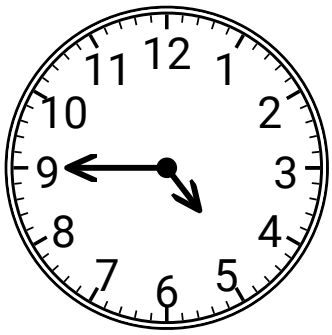

Quarter to 5:00

3)

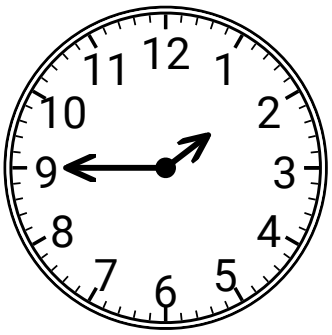

Quarter to 2:00

4)

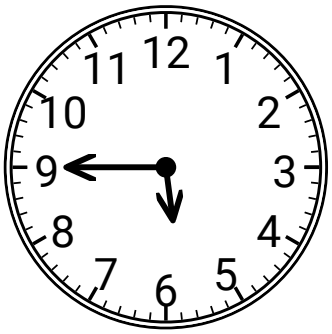

Quarter to 6:00

5)

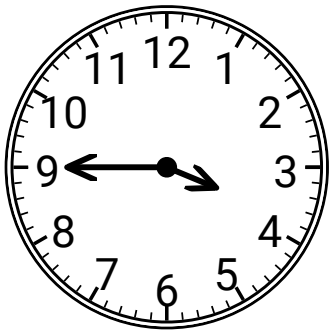

Quarter to 4:00

6)

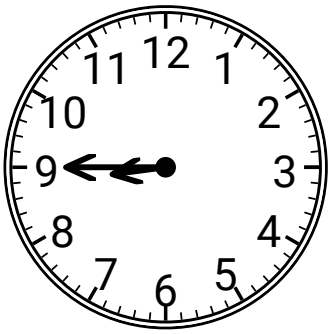

Quarter to 9:00

7)

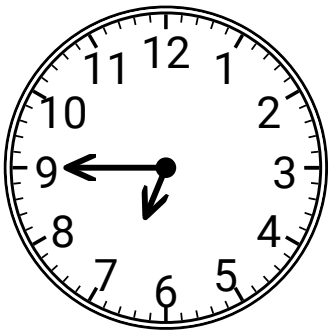

Quarter to 7:00

8)

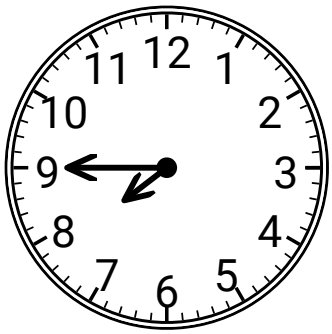

Quarter to 8:00

9)

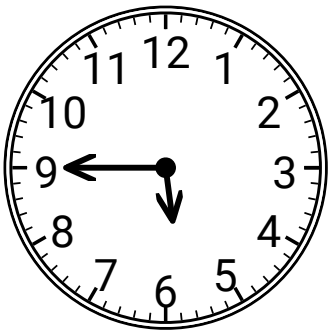

Quarter to 6:00

TEMPLATETROVE.COM