Telling Time Worksheet #4-2

Solutions

1) 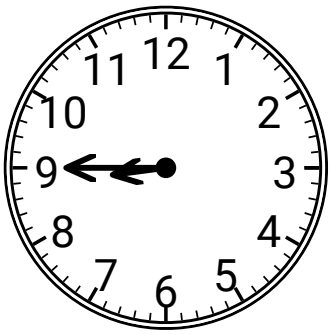

Quarter to 9:00

2) 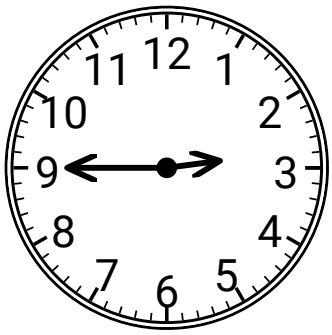

Quarter to 3:00

3) 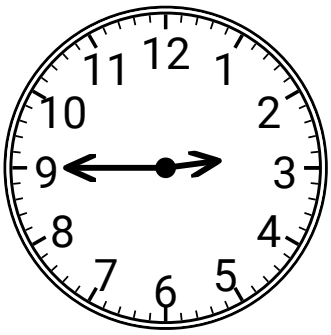

Quarter to 3:00

4) 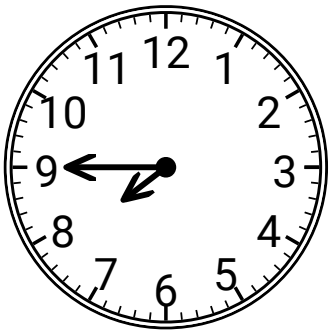

Quarter to 8:00

5) 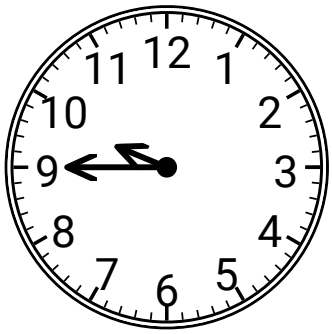

Quarter to 10:00

6) 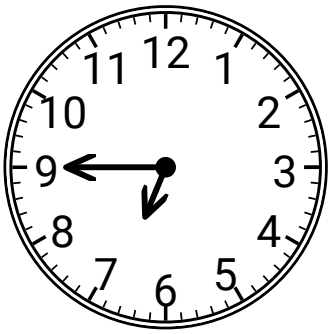

Quarter to 7:00

7) 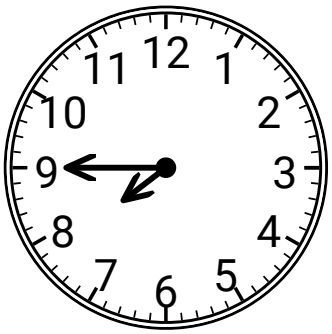

Quarter to 8:00

8) 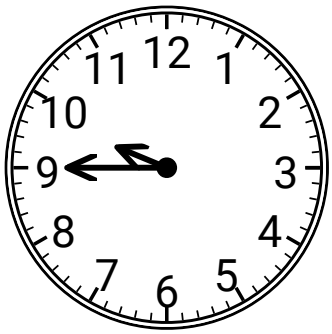

Quarter to 10:00

9) 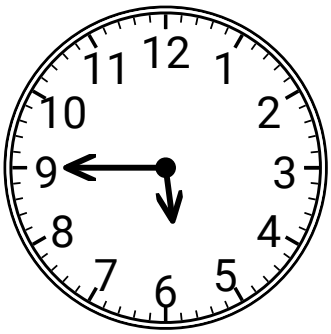

Quarter to 6:00

TEMPLATETROVE.COM