Telling Time Worksheet #2

Write the time shown below each clock.

1)

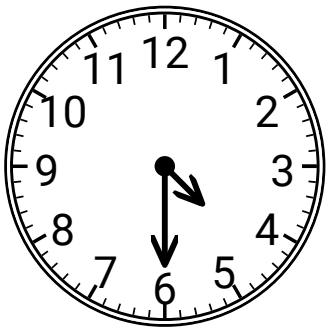

Half past _____

2)

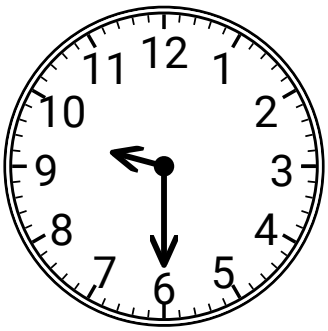

Half past _____

3)

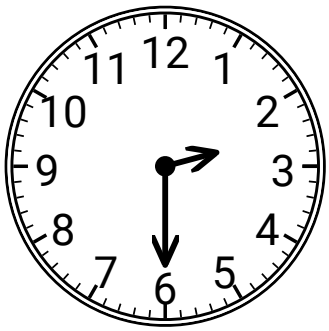

Half past _____

4)

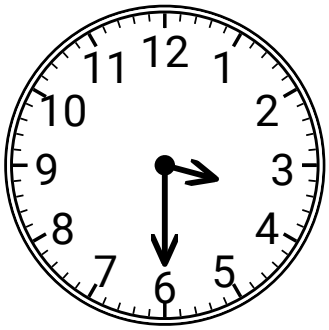

Half past _____

5)

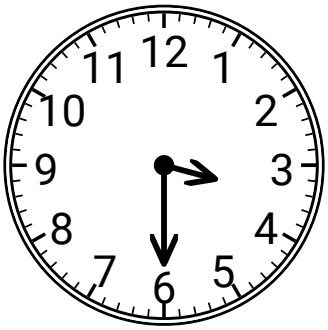

Half past _____

6)

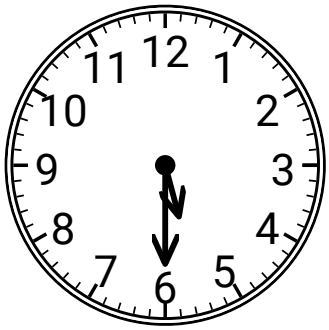

Half past _____

7)

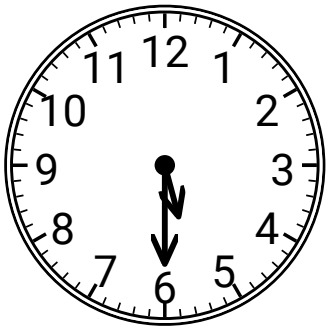

Half past _____

8)

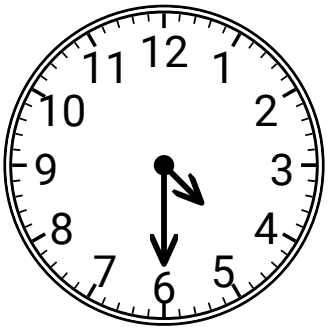

Half past _____

9)

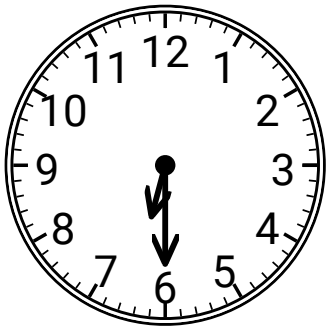

Half past _____

TEMPLATETROVE.COM