Telling Time Worksheet #2-2

Write the time shown below each clock.

1) 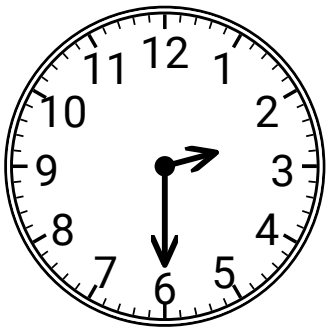

Half past _____

2) 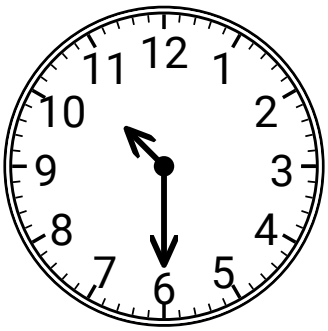

Half past _____

3) 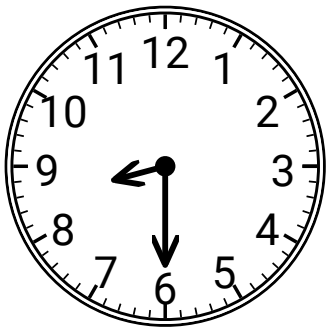

Half past _____

4) 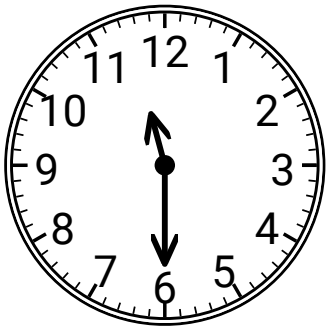

Half past _____

5) 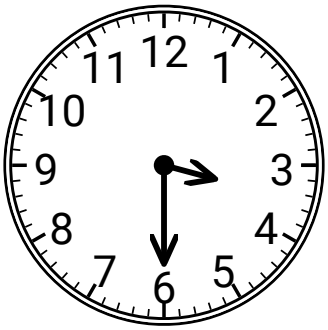

Half past _____

6) 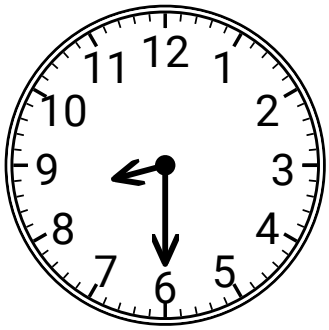

Half past _____

7) 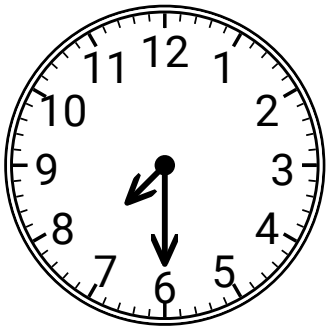

Half past _____

8) 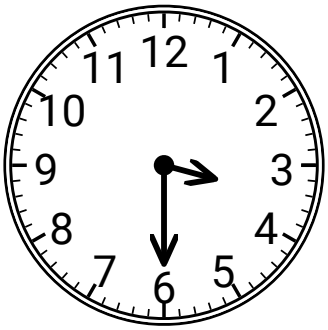

Half past _____

9) 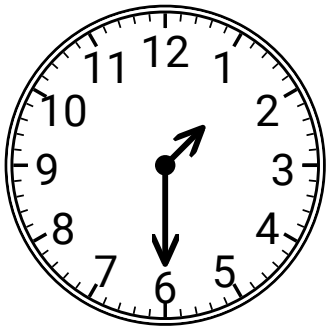

Half past _____

TEMPLATETROVE.COM