Telling Time Worksheet #1

Solutions

1)

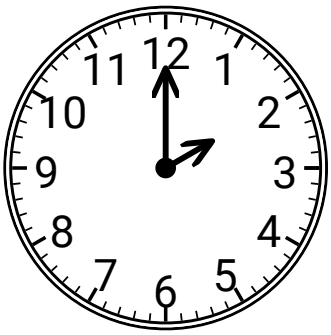

2 o'clock

2)

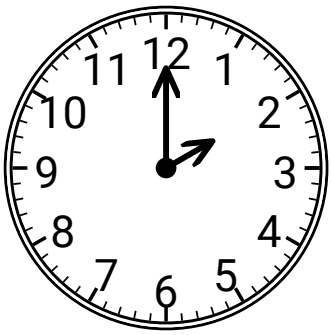

2 o'clock

3)

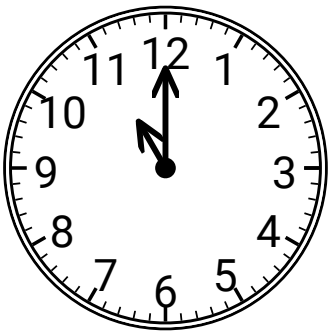

11 o'clock

4)

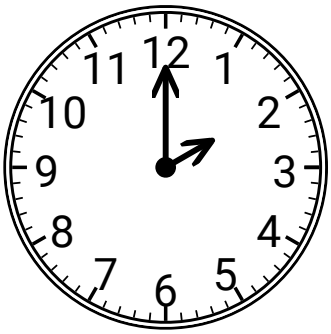

2 o'clock

5)

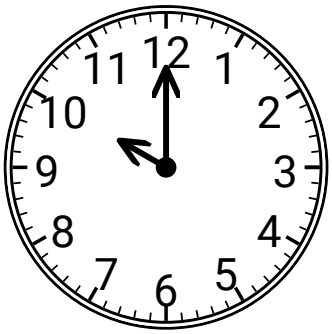

10 o'clock

6)

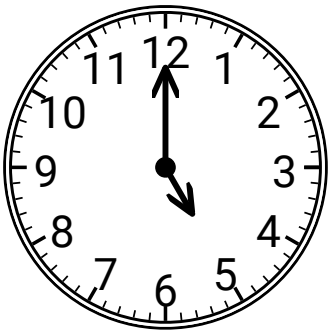

5 o'clock

7)

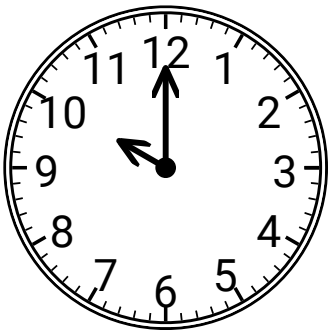

10 o'clock

8)

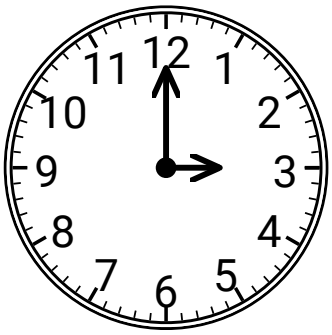

3 o'clock

9)

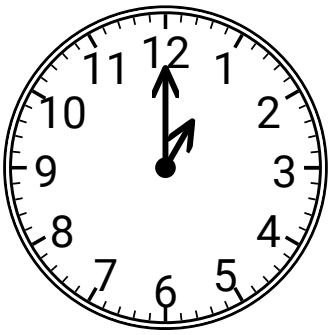

1 o'clock

TEMPLATETROVE.COM