Missing Numbers Worksheet #3

Solutions

1) 2 3 4 5 6 7 8 9

2) 1 2 3 4 5 6 7 8

3) 3 4 5 6 7 8 9 10

4) 2 3 4 5 6 7 8 9

5) 1 2 3 4 5 6 7 8

6) 2 3 4 5 6 7 8 9