Missing Numbers Worksheet #3-4

Solutions

1) 2 3 4 5 6 7 8 9

2) 2 3 4 5 6 7 8 9

3) 3 4 5 6 7 8 9 10

4) 1 2 3 4 5 6 7 8

5) 3 4 5 6 7 8 9 10

6) 1 2 3 4 5 6 7 8