Counting Base 10 Blocks Worksheet #3-2

Count the blocks by tens and ones and write the answer.

1)

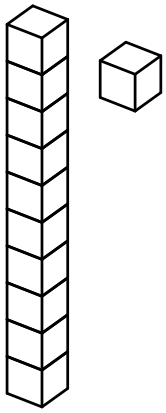

2)

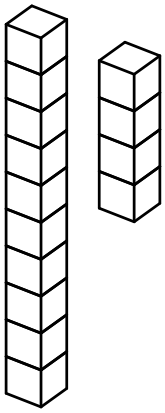

3)

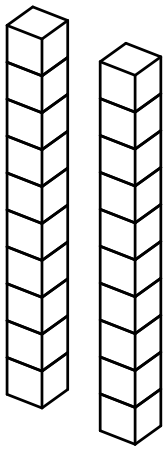

4)

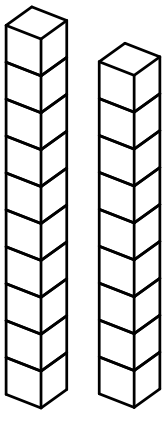